Small steps

Year 1

© White Rose Maths 2022

Small steps

Step 1	Count within 20
Step 2	Understand 10
Step 3	Understand 11, 12 and 13
Step 4	Understand 14, 15 and 16
Step 5	Understand 17, 18 and 19
Step 6	Understand 20
Step 7	1 more and 1 less
Step 8	The number line to 20

© White Rose Maths 2022

Small steps

Step 9	Use a number line to 20
Step 10	Estimate on a number line to 20
Step 11	Compare numbers to 20
Step 12	Order numbers to 20

© White Rose Maths 2022

Small steps

Step 1	Add by counting on within 20
Step 2	Add ones using number bonds
Step 3	Find and make number bonds to 20
Step 4	Doubles
Step 5	Near doubles
Step 6	Subtract ones using number bonds
Step 7	Subtraction – counting back
Step 8	Subtraction – finding the difference

© White Rose Maths 2022

Small steps

Step 9	Related facts
Step 10	Missing number problems

© White Rose Maths 2022

Small steps

Step 1	Count from 20 to 50
Step 2	20, 30, 40 and 50
Step 3	Count by making groups of tens
Step 4	Groups of tens and ones
Step 5	Partition into tens and ones
Step 6	The number line to 50
Step 7	Estimate on a number line to 50
Step 8	1 more, 1 less

© White Rose Maths 2022

Small steps

Step 1	Compare lengths and heights
Step 2	Measure length using objects
Step 3	Measure length in centimetres

© White Rose Maths 2022

Small steps

Step 1	Heavier and lighter
Step 2	Measure mass
Step 3	Compare mass
Step 4	Full and empty
Step 5	Compare volume
Step 6	Measure capacity
Step 7	Compare capacity

© White Rose Maths 2022